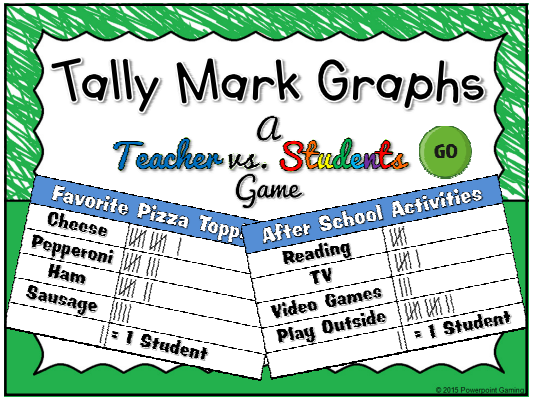

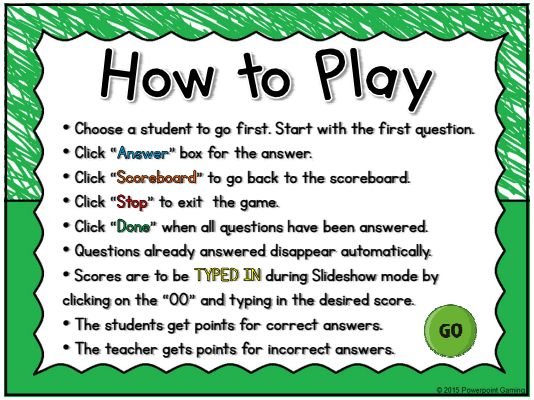

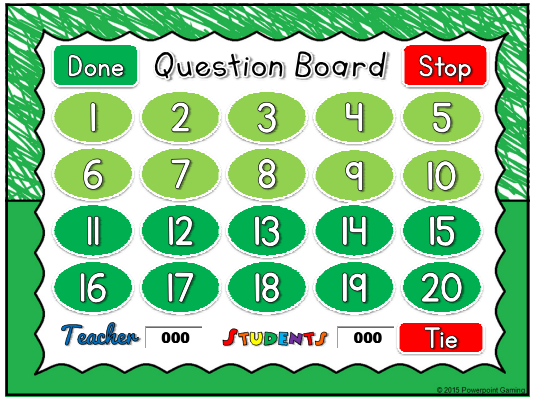

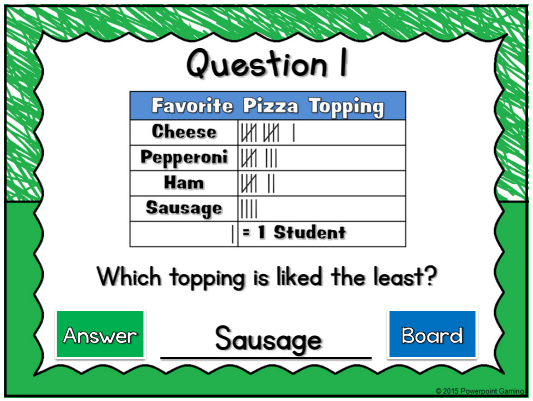

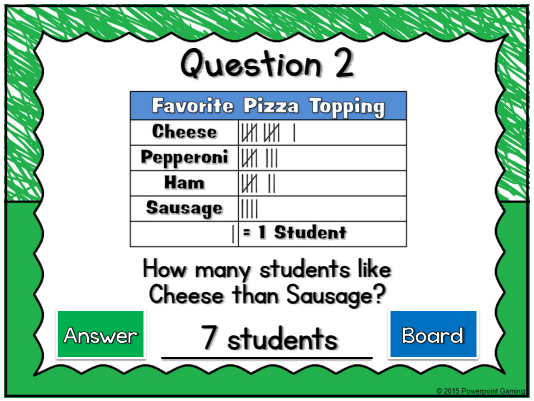

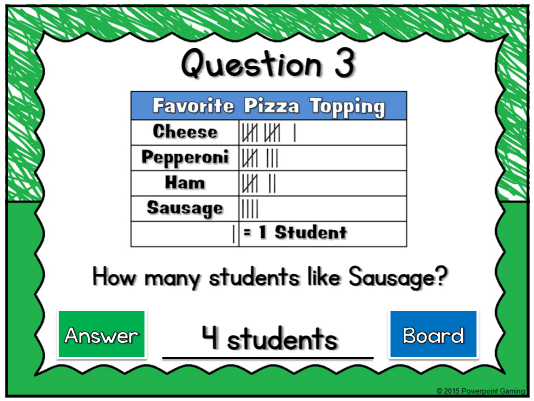

By purchasing this product, you agree not to share, resell, copy, or alter this product in anyway. You agree not share without the purchase of multiple licenses.

Question 11

After School Activities	
Reading	卌
TV	卌 |
Video Games	|||
Play Outside	卌 卌 ||
|	= 1 Student

How many students Play Outside?

Answer 12 students Board

© 2015 Powerpoint Gaming

Question 12

After School Activities	
Reading	卌
TV	卌 |
Video Games	|||
Play Outside	卌 卌 ||
|	= 1 Student

How many students watch TV?

Answer 6 students Board

© 2015 Powerpoint Gaming

Question 13

After School Activities	
Reading	卌
TV	卌 |
Video Games	|||
Play Outside	卌 卌 ||
|	= 1 Student

How many more students do Reading than play Video Games?

Answer 3 students Board

© 2015 Powerpoint Gaming

Question 14

After School Activities	
Reading	卌
TV	卌 |
Video Games	|||
Play Outside	卌 卌 ||
|	= 1 Student

Which activity do students do the least?

Answer Video Games Board

© 2015 Powerpoint Gaming

Question 15

After School Activities	
Reading	卌
TV	卌 |
Video Games	|||
Play Outside	卌 卌 ||
|	= 1 Student

How many students do Reading?

Answer 5 students Board

© 2015 Powerpoint Gaming

Question 16

After School Activities	
Reading	卌
TV	卌 |
Video Games	|||
Play Outside	卌 卌 ||
|	= 1 Student

How many more students Play Outside than play Video Games?

Answer 9 students Board

© 2015 Powerpoint Gaming

By purchasing this product, you agree not to share, resell, copy, or alter this product in anyway. You agree not share without the purchase of multiple licenses.